Kuta Software - Infinite Geometry

Name_____

More Nets of Solids

Date_____ Period____

Identify each solid given its net.

1)

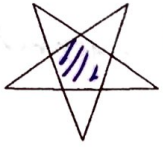

pentagonal pyramid

2)

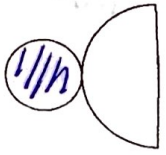

cone

3)

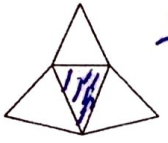

triangular pyramid

4)

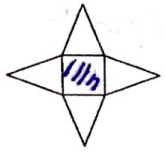

square pyramid

5)

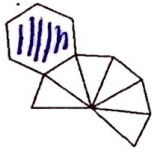

hexagonal pyramid

6)

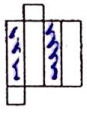

rectangular ~~pyramid~~ prism

7)

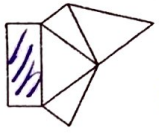

rectangular pyramid

8)

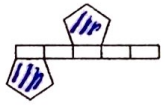

pentagonal prism

Sketch the net of each solid. Label the measurements given.

9)

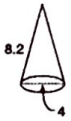

10)

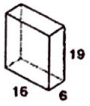

11)

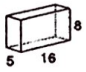

12)

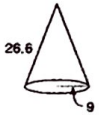

Sketch the solid that can be created from each net. Label the measurements given.

13)

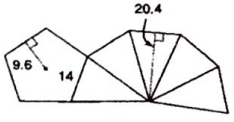

pent. pyramid

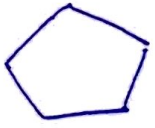

14)

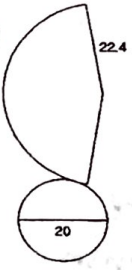

cone

15)

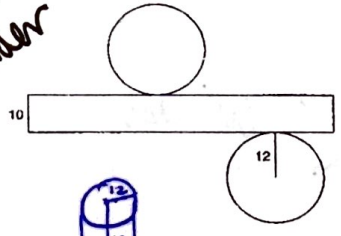

cylinder

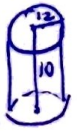

16)

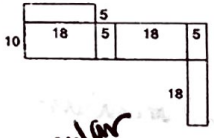

rectangular prism

Kuta Software - Infinite Geometry

Name_____

Identifying Solid Figures

Date_____ Period____

Name each figure.

1) 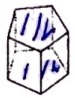

pent. prism

2) 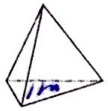

triangular pyramid

3) 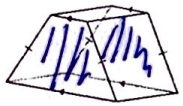

trapezoidal prism

4) 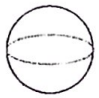

sphere

5) 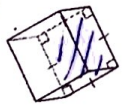

square prism

6) 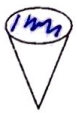

Cone

7) 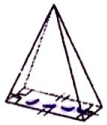

rectangular pyramid

8) 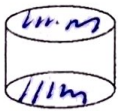

cylinder

9) 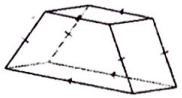

trapezoidal prism

10) 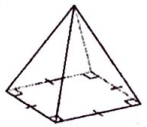

square pyramid

11) 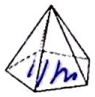

pentagonal pyramid

12) 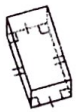

rect. prism

13) 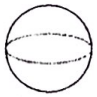

sphere

14) 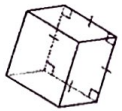

square prism

15) 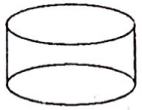

cylinder

16) 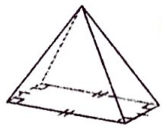

rect. pyramid

Sketch the net of each solid. Label the measurements given.

9)

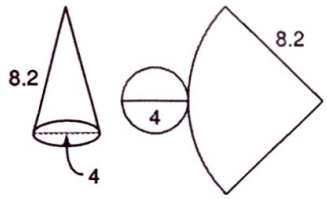

10)

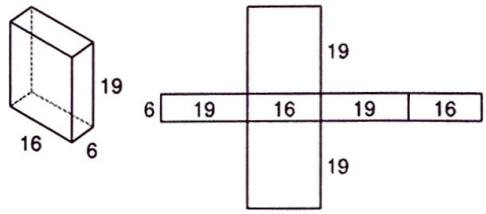

11)

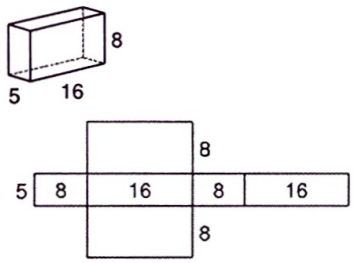

12)

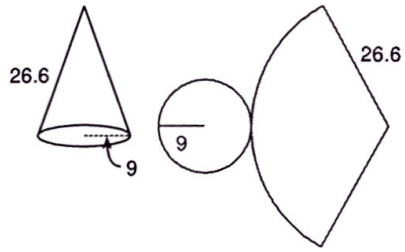

Sketch the solid that can be created from each net. Label the measurements given.

13)

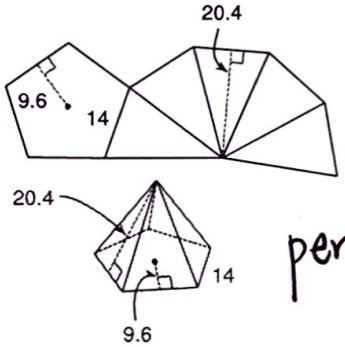

pentagonal pyramid

14)

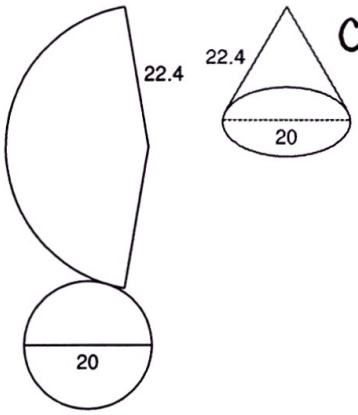

cone

15)

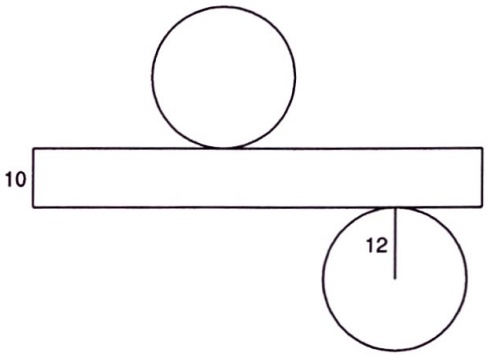

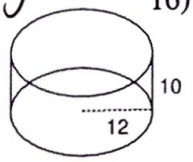

cylinder

16)

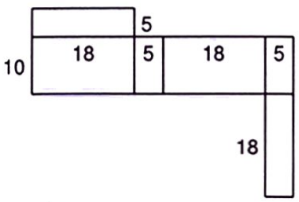

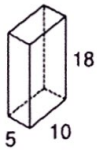

rectangular prism

Create your own worksheets like this one with **Infinite Geometry**. Free trial available at KutaSoftware.com